MATH 151, Spring 2021
COMMON EXAM 1 - ONLINE EXAM VERSION A

The 5 workout problems make up 43 points of the exam and the 19 multiple choice problems make up 57 points (3 points each), for a total of 100 points. **No calculator is allowed!**

PART I: WORK OUT PROBLEMS

Directions: Present each of your solutions on an empty sheet/side of paper. *Show all of your work* neatly and concisely and *box your final answer*. You will be graded not merely on the final answer, but also the quality and correctness of the work leading up to it.

1. (8 pts) Use the **definition** of the derivative to find $f'(x)$ for $f(x) = \sqrt{8-x}$. *No shortcuts are allowed!*

2. (8 pts) Consider the function $g(x) = \begin{cases} 3x^2 + A, & \text{if } x < -2, \\ Bx - 7, & \text{if } x = -2, \\ Ax + 3, & \text{if } x > -2. \end{cases}$

   Find the values of A and B that will make $g(x)$ continuous. If no such values exist, then explain why.

3. (7 pts) A pilot steers a plane in the direction 210° counterclockwise from the positive x-axis at a speed of 400 mph. The wind is blowing in a direction 60° counterclockwise from the positive x-axis at a speed of 20 mph. Find the true (resultant) velocity **vector** of the plane. (Your answer should be a vector.)

4. (14 pts) Evaluate these limits. Do not use the L'Hôpital method.

   (a) $\displaystyle\lim_{x\to 7^+} \frac{x^2 - 4x - 21}{|7-x|}$ (b) $\displaystyle\lim_{x\to 3} \frac{\frac{1}{x} - \frac{1}{3}}{3x - x^2}$ (c) $\displaystyle\lim_{x\to -4} \frac{x+4}{\sqrt{x^2+9} - 5}$

5. (6 pts) Consider the function $f(x) = \begin{cases} 16 - x^2, & \text{if } x \le -1, \\ 8 - 5x, & \text{if } -1 < x \le 3, \\ x^3 + 1, & \text{if } x > 3. \end{cases}$

   (a) Evaluate $\displaystyle\lim_{x\to 3} f(x)$, or explain why it does not exist.

   (b) Evaluate $\displaystyle\lim_{x\to -1^+} f(x)$, or explain why it does not exist.

Multiple choice problems begin on the next page...

PART II: Multiple Choice. 3 points each

6.

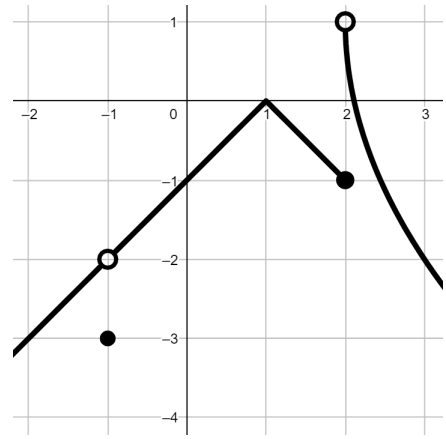

The following is the graph of a function $y = f(x)$. Which of the following statements concerning the graph is **TRUE**?

(a) $f(2) = 1$

(b) $f(x)$ is continuous at $x = -1$

(c) $f(x)$ is continuous from the left at $x = 2$

(d) $\lim_{x \to 2^+} f(x) = -1$

(e) $\lim_{x \to -1} f(x)$ does not exist

7. The displacement (in feet) of a particle moving in a straight line is given by $s(t) = t^2 + 5t - 6$, where t is measured in seconds. Find the average velocity over the interval $[1, 4]$.

(a) $\frac{15}{2}$ ft/s

(b) 30 ft/s

(c) $\frac{10}{3}$ ft/s

(d) 0 ft/s

(e) 10 ft/s

8. Given $\mathbf{a} = \langle 2, -1 \rangle$ and $\mathbf{b} = \langle 1, -3 \rangle$, find the scalar projection of $\mathbf{b}$ onto $\mathbf{a}$.

(a) $\frac{5}{\sqrt{5}}$

(b) $\frac{1}{2}\mathbf{i} - \frac{3}{2}\mathbf{j}$

(c) 1

(d) $2\mathbf{i} - \mathbf{j}$

(e) $\frac{5}{\sqrt{10}}$

9. Which of the following are parametric equations of a line passing through the point $(3, -7)$ and perpendicular to the vector $\langle 6, -5 \rangle$?

(a) $x = -7 - 6t, y = 3 + 5t$

(b) $x = 3 + 5t, y = -7 + 6t$

(c) $x = 3 - 6t, y = -7 + 5t$

(d) $x = -7 + 5t, y = 3 + 6t$

(e) $x = 3 - 5t, y = -7 + 6t$

10. Evaluate $\lim_{x \to 3} \dfrac{2x^2 + 6x}{x^2 - 2x - 15}$.

(a) 3
(b) ∞
(c) -3
(d) $-\infty$
(e) $-\dfrac{3}{2}$

11. Evaluate $\lim_{x \to -\infty} \dfrac{8x + 3}{\sqrt{5x + 16x^2}}$.

(a) -2
(b) $\dfrac{8}{\sqrt{5}}$
(c) $\dfrac{1}{2}$
(d) $-\dfrac{1}{2}$
(e) 2

12. Find the point of intersection of the following two lines, if it exists.

$$L_1 : \mathbf{r}(t) = \langle 7 - 3t, 4 + t \rangle$$
$$L_2 : \mathbf{r}(s) = \langle 1 + s, 2 + s \rangle$$

(a) the lines do not interest
(b) $(1, 3)$
(c) $(2, 5)$
(d) $(3, 4)$
(e) $(4, 5)$

13. Simplify $\sin\left(\arccos\left(\dfrac{x}{3}\right)\right)$, $-3 < x < 3$, to an algebraic expression.

(a) $\dfrac{\sqrt{9 - x^2}}{3}$
(b) $\dfrac{x}{\sqrt{9 - x^2}}$
(c) $\dfrac{\sqrt{9 + x^2}}{x}$
(d) $\dfrac{3}{\sqrt{9 - x^2}}$
(e) $\dfrac{\sqrt{9 - x^2}}{x}$

14. Evaluate $\lim_{x \to -\infty} \arctan\left(\frac{6x + x^3}{2x - 5x^2}\right)$.

(a) ∞
(b) 0
(c) $-\infty$
(d) $\frac{\pi}{2}$
(e) $-\frac{\pi}{2}$

15. Which of the following statements is true regarding the equation $4 = x^5 + 2x$?

(a) A solution exists on the interval $(1, 2)$ by the Squeeze Theorem
(b) A solution exists on the interval $(1, 2)$ by the Intermediate Value Theorem
(c) A solution exists on the interval $(0, 1)$ by the Squeeze Theorem
(d) A solution exists on the interval $(0, 1)$ by the Intermediate Value Theorem
(e) the equation has no real number solutions

16. Find the cosine of the angle between the vectors $\langle -4, 2\rangle$ and $\langle 1, 5\rangle$.

(a) $\frac{6}{\sqrt{20}\sqrt{26}}$
(b) $-\frac{40}{\sqrt{20}}$
(c) $\frac{6}{\sqrt{26}}$
(d) $-\frac{40}{\sqrt{20}\sqrt{26}}$
(e) $\frac{6}{\sqrt{20}}$

17. A sled is pulled along a level path by a rope. A 30-lb force acting an angle $60°$ above the horizontal moves the sled 6 ft. Find the work done by the force.

(a) $90\sqrt{3}$ J
(b) 180 J
(c) $90\sqrt{2}$ J
(d) 45 J
(e) 90 J

18. Evaluate $\lim_{x \to \infty} \frac{7e^{6x} - 5e^{-3x}}{4e^{6x} + 2e^{-3x}}$.

(a) $-\frac{5}{2}$
(b) 0
(c) $\frac{7}{4}$
(d) ∞
(e) $-\infty$

19. Find the distance between the point $(-2, 5)$ to the line $y = \frac{1}{3}x + 1$.

(a) $\frac{17}{\sqrt{29}}$

(b) $\frac{14}{\sqrt{10}}$

(c) $\frac{2}{\sqrt{10}}$

(d) $\frac{14}{\sqrt{20}}$

(e) $\frac{2}{\sqrt{20}}$

20. Find all vertical asymptotes of the function $f(x) = \frac{x^2 - 9}{x^3 + x^2 - 12x}$

(a) $x = 0$, $x = -4$, and $x = 3$

(b) $x = 0$ and $x = -4$

(c) $x = 0$ and $x = 3$

(d) $x = -4$ and $x = 3$

(e) $x = -4$ only

21. Find a vector of length 4 in the same direction as the vector from the point $(3, -5)$ and $(-2, 7)$.

(a) $\langle -20, 48 \rangle$

(b) $\left\langle -\frac{20}{\sqrt{13}}, \frac{48}{\sqrt{13}} \right\rangle$

(c) $\left\langle -\frac{5}{4}, 3 \right\rangle$

(d) $\left\langle -\frac{20}{13}, \frac{48}{13} \right\rangle$

(e) $\left\langle \frac{20}{13}, -\frac{48}{13} \right\rangle$

22. Evaluate $\lim_{x \to -5^+} \frac{2 - x}{x^2 + 4x - 5}$.

(a) $-\infty$

(b) -1

(c) 0

(d) $-\frac{2}{5}$

(e) ∞

23.

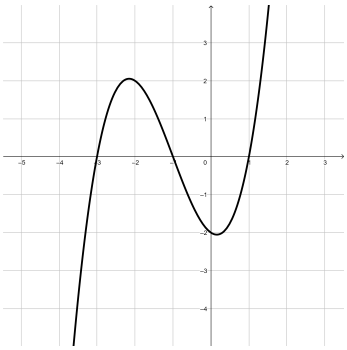

The following is the graph of graph of $f'(x)$.

Which of the following is the graph of $f(x)$?

(a)

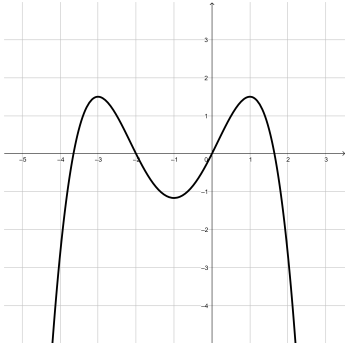

(b)

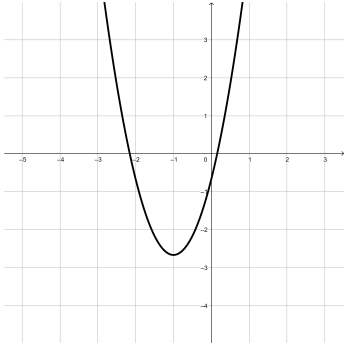

(c)

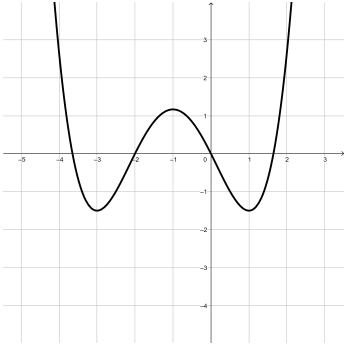

(d)

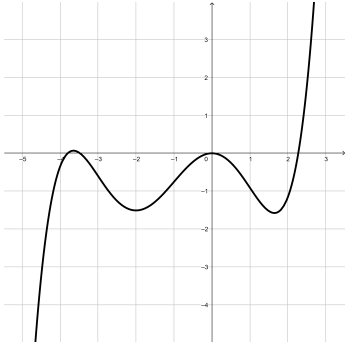

(e)

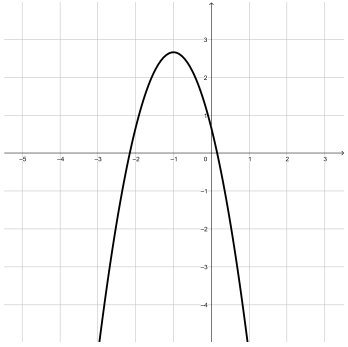

24. Given $f(x) = x^3 - 3x + 1$ and $f'(x) = 3x^2 - 3$, find the equation of the tangent line to $f(x)$ at $x = -2$.

(a) $y = 3x - 1$
(b) $y = 3x + 17$
(c) $y = 9x - 1$
(d) $y = 3x + 5$
(e) $y = 9x + 17$